Measuring lengths using a ruler

Grade 1 Measurement Worksheet

Measure the following objects using the ruler provided.

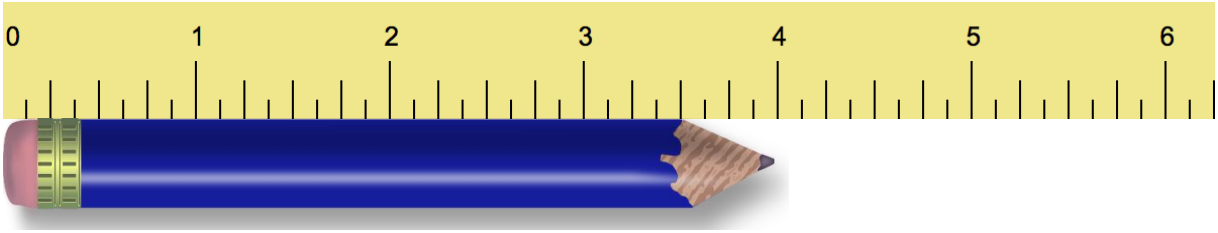

Length: _____ inches

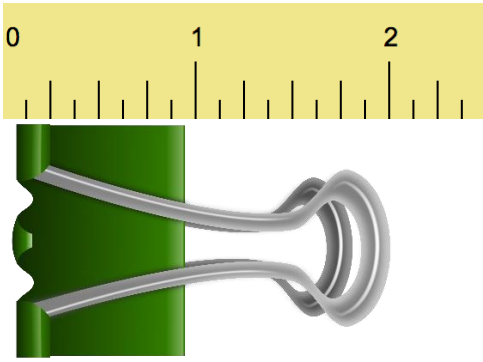

Length: _____ inches

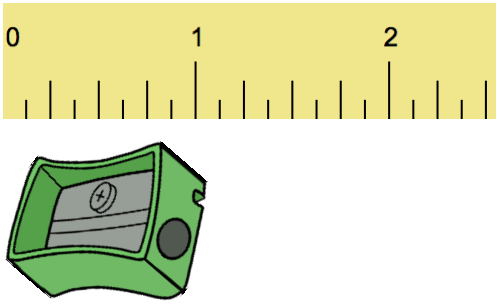

Length: _____ inches

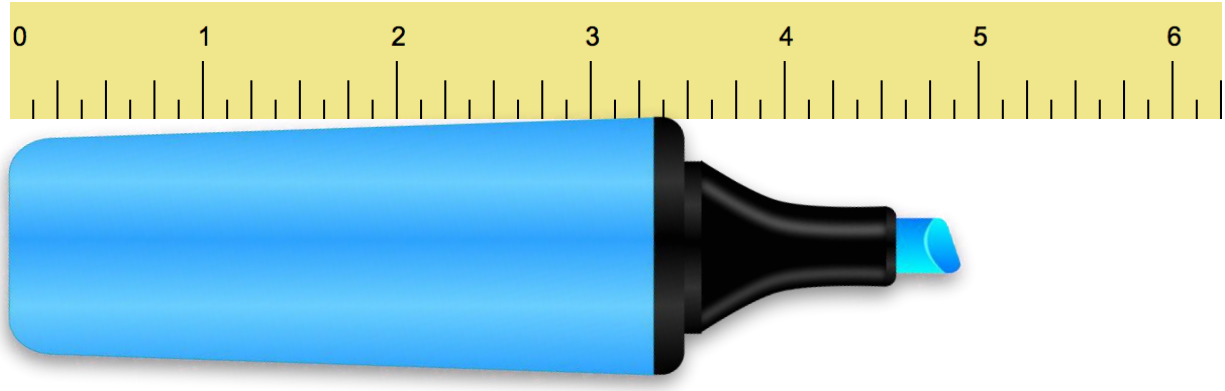

Length: _____ inches

Answers

Pencil:	4 inches
Clip:	2 inches
Sharpener:	1 inch
Marker:	5 inches